How Much Do the Ice Creams Cost?

How much does each ice cream cost? Look at the coins and write the total amount in the circle. Don't forget to write the p sign after the number!

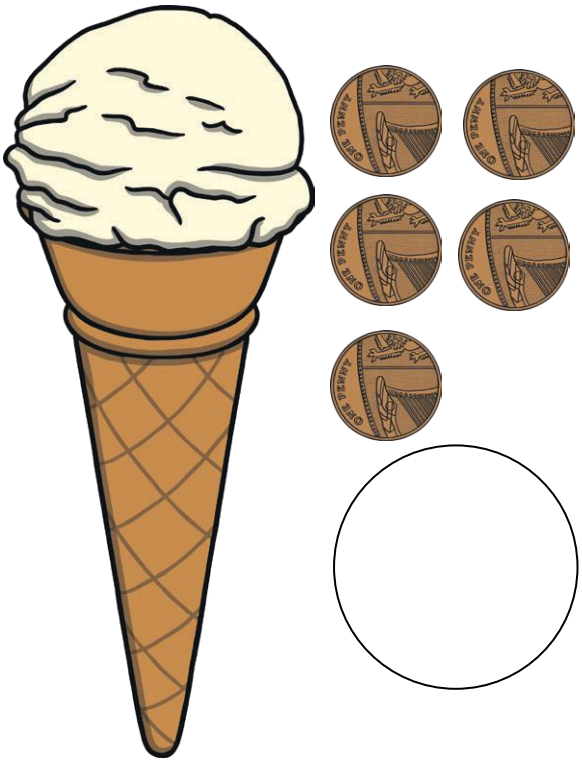

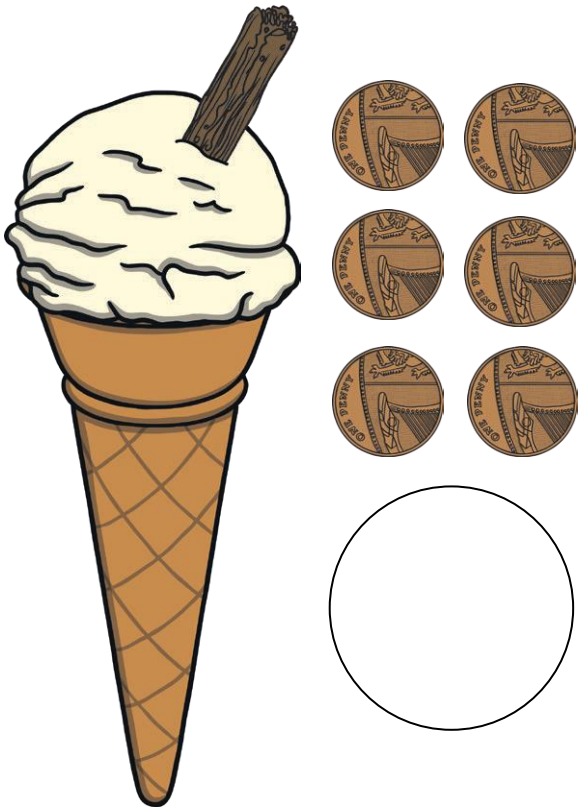

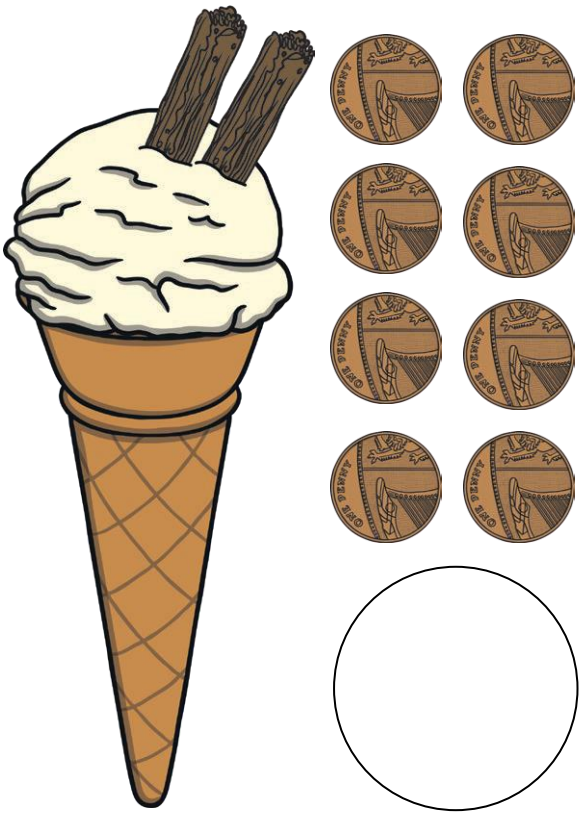

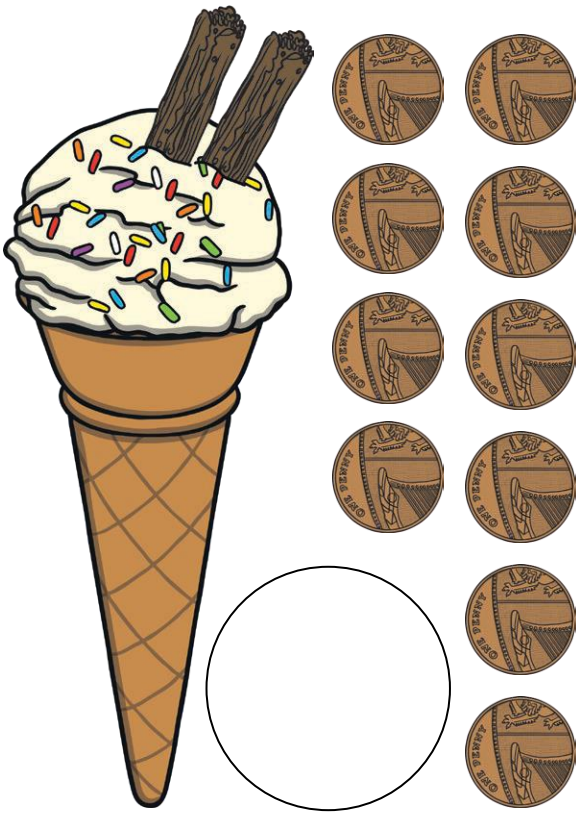

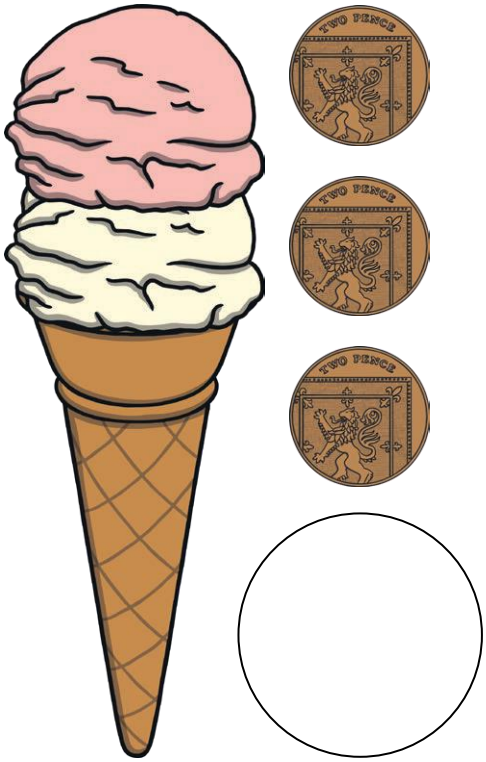

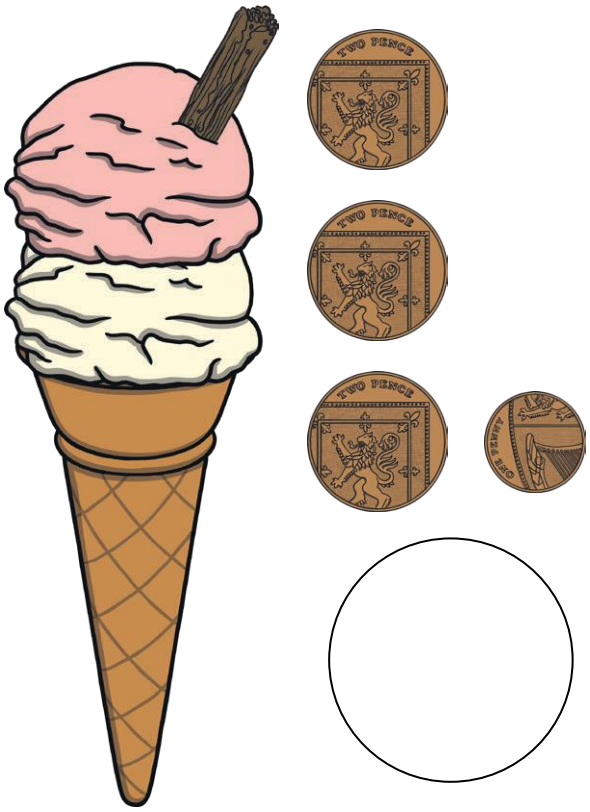

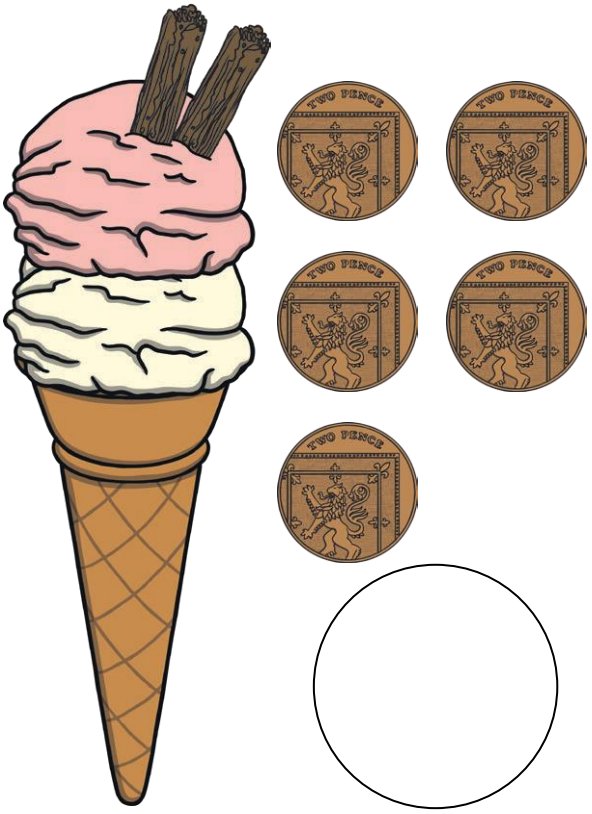

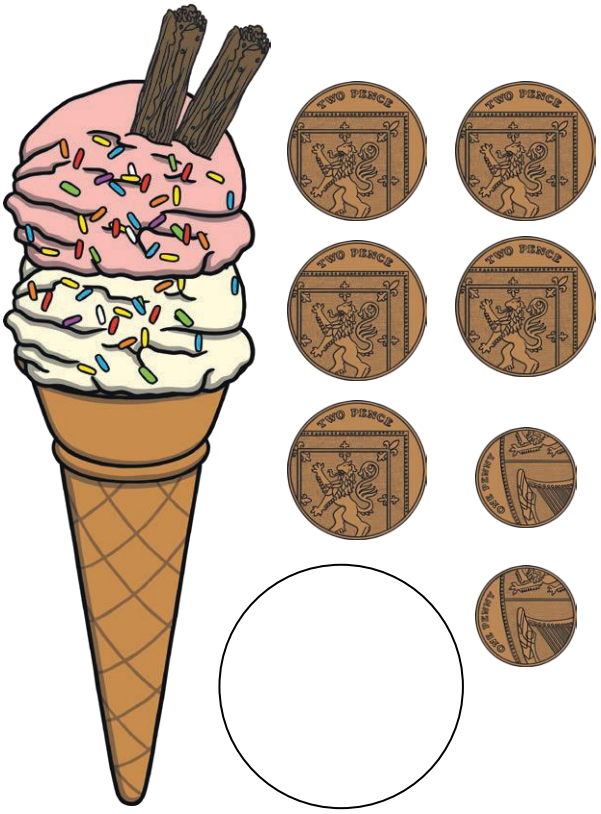

visit twinkl.com

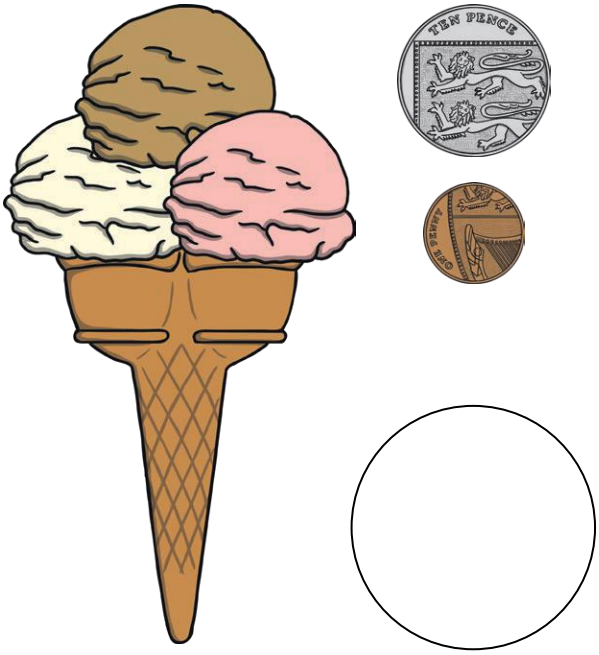
TEN PENCE
ONE PENNY

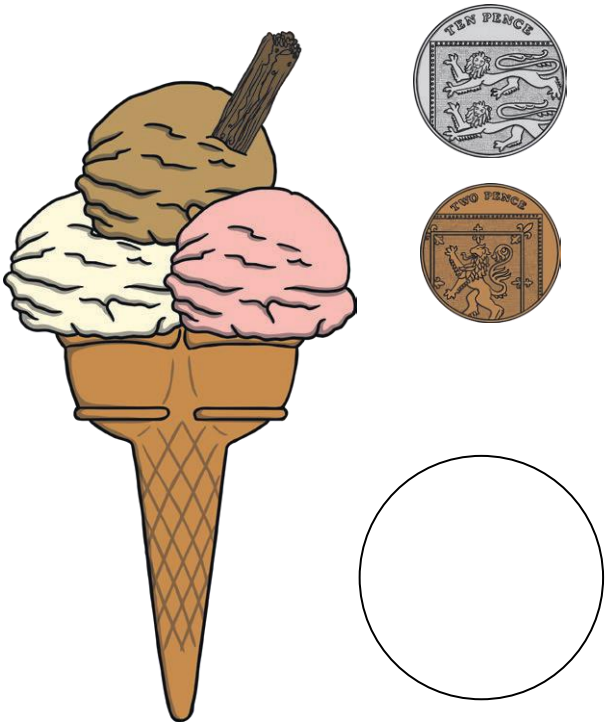
TEN PENCE
TWO PENCE

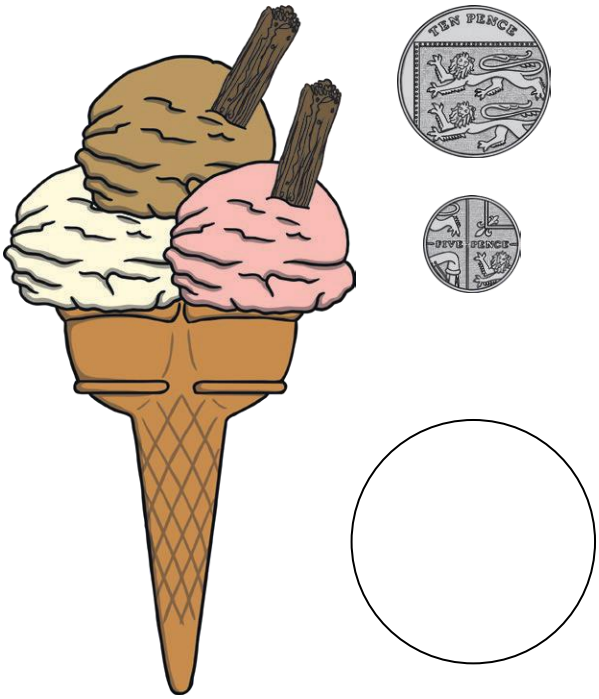
TEN PENCE
FIVE PENCE

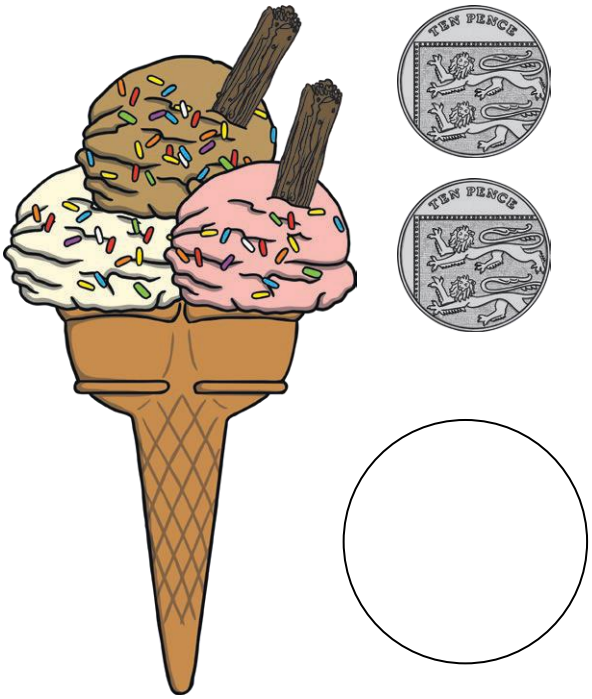
TEN PENCE
TEN PENCE

Extension: can you draw your own ice cream and make up a price. Then can you use your coins to buy your ice cream?

visit twinkl.com